G3 Symétrie axiale

Fiche 1 : Axe de symétrie

1 Indique si chaque figure a un axe de symétrie.

a.		b.		c.		d.	
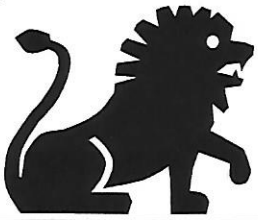		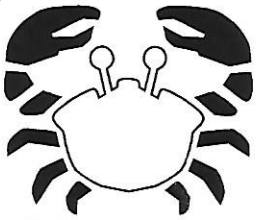		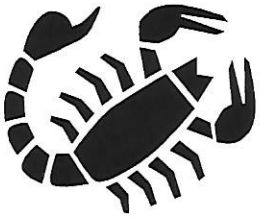		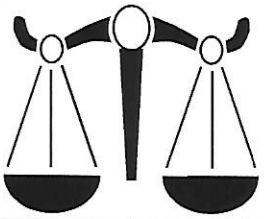	
Oui	Non	Oui	Non	Oui	Non	Oui	Non

2

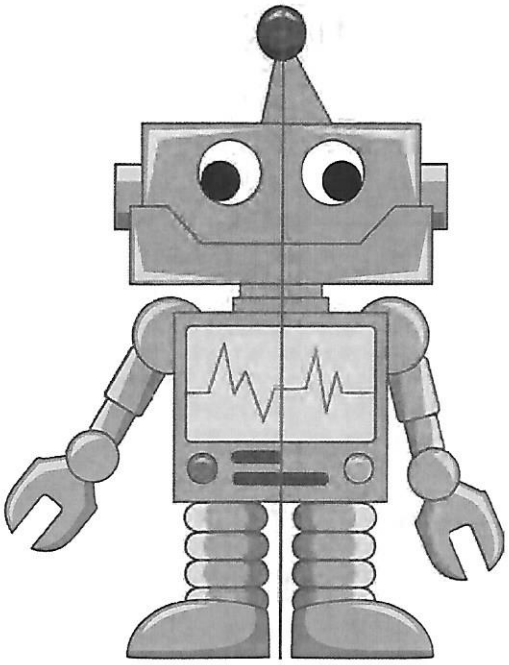

Entoure les erreurs de symétrie sur la partie droite du robot.

3

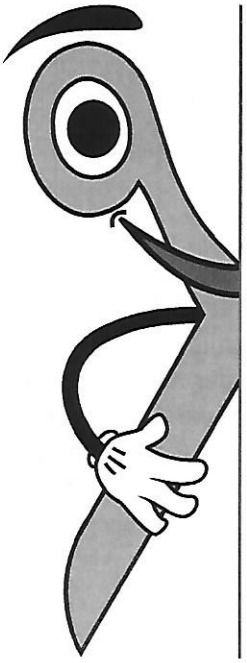

Complète cette figure par symétrie par rapport à l'axe rouge en utilisant un calque. ou par transparence

4

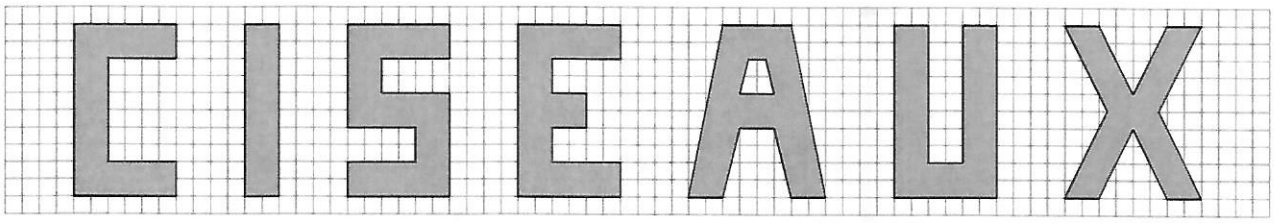

Trace le(s) axe(s) de symétrie de chaque lettre du mot CISEAUX.

La symétrie

Tracer des axes de symétrie

Date :

1

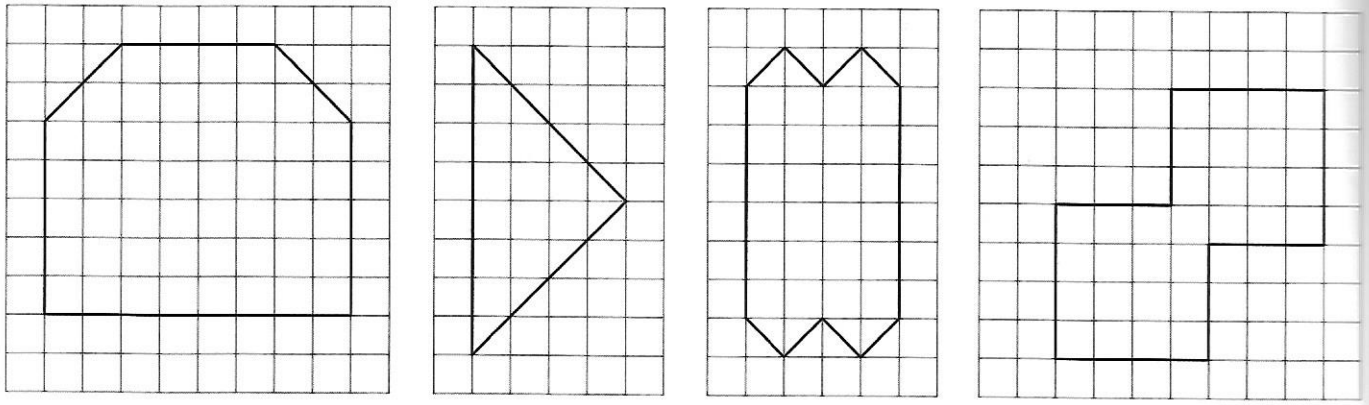

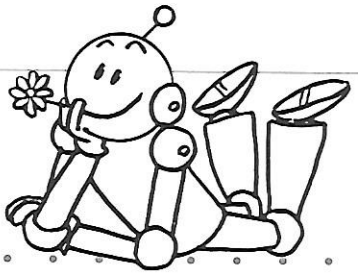

Trace les axes de symétrie.

2

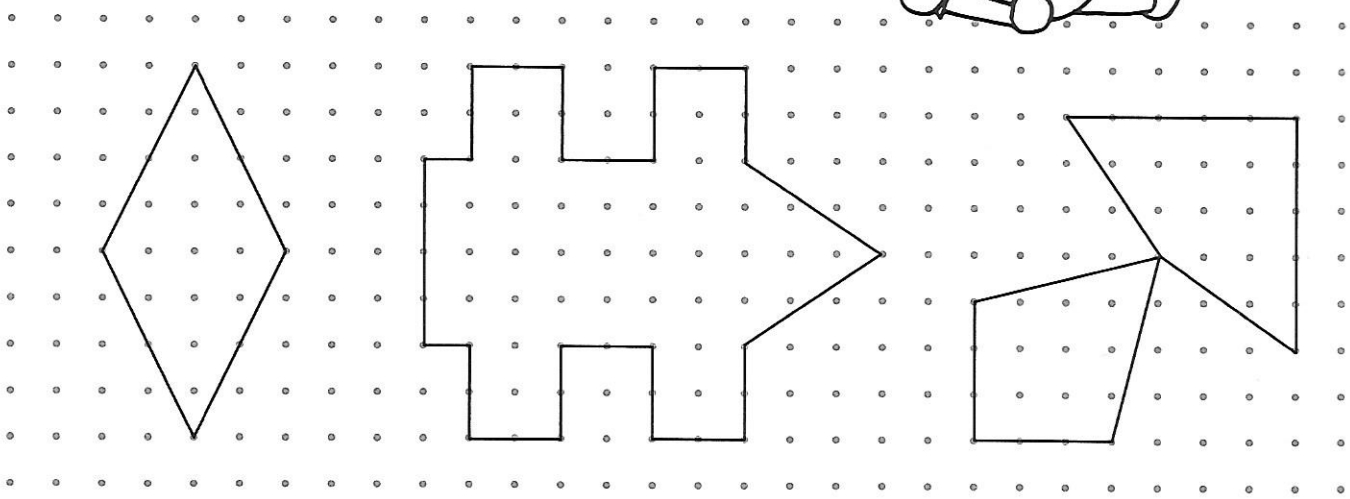

Trace les axes de symétrie.

3

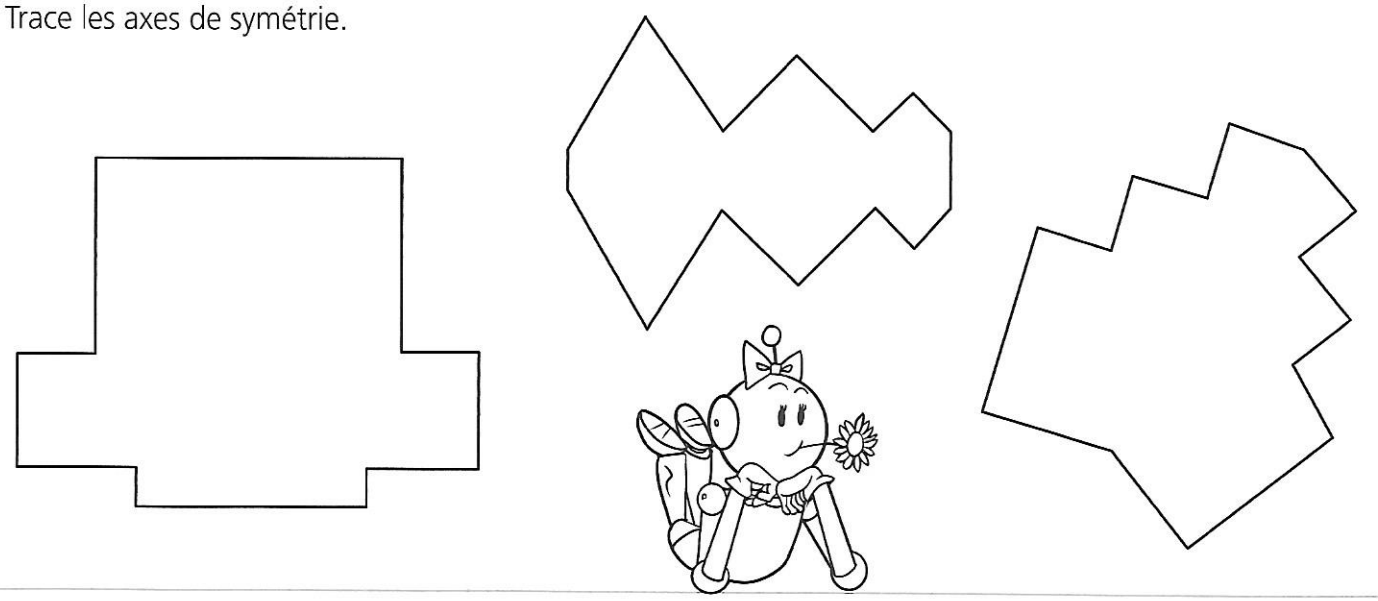

Trace les axes de symétrie.